Name: _____ Score: _____

Reading Thermometers

Write the temperature shown on each thermometer:

1) 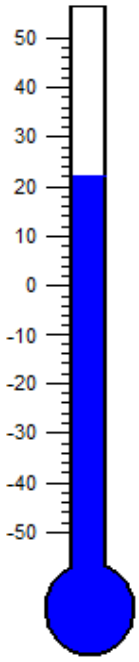

_____ °C

2) 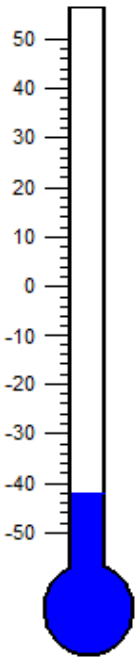

_____ °C

3) 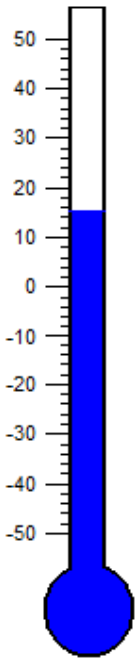

_____ °C

4) 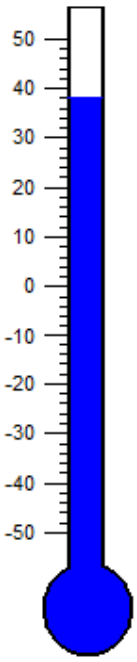

_____ °C

5) 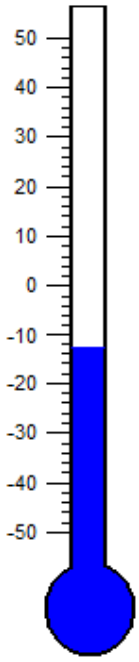

_____ °C

6) 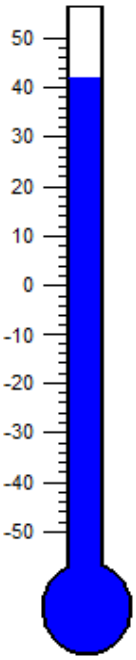

_____ °C

7) 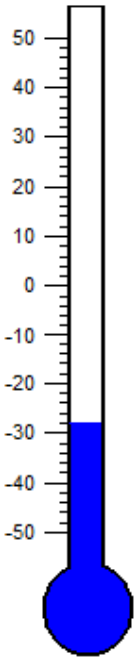

_____ °C

8) 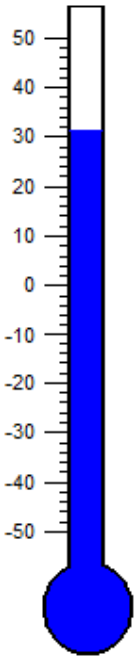

_____ °C

9) 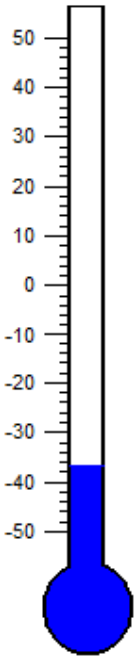

_____ °C

10) 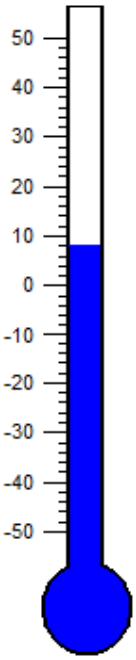

_____ °C

Name: _____ Score: _____

Answer Key

Write the temperature shown on each thermometer:

1) 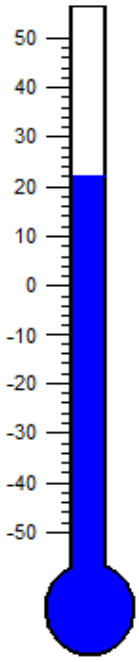

22 °C

2) 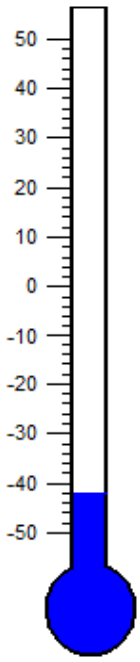

—42 °C

3) 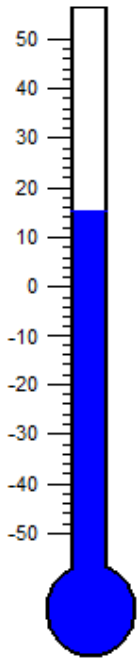

15 °C

4) 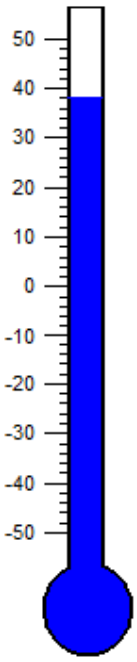

38 °C

5) 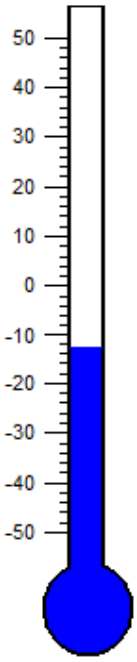

—13 °C

6) 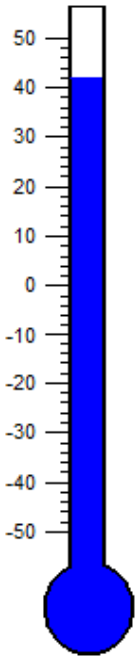

42 °C

7) 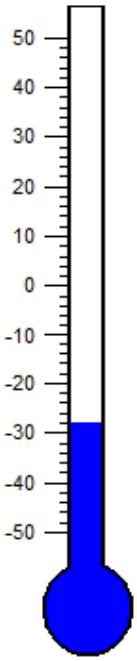

—28 °C

8) 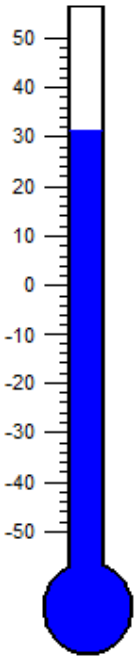

31 °C

9) 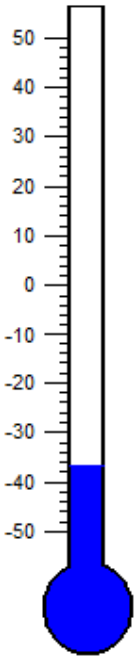

—37 °C

10) 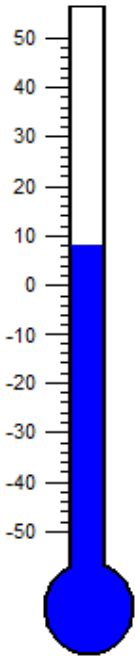

8 °C